Ice cube melting investigation

Can you order the pictures, based on the placement of the ice cubes, to show which melted fastest to the slowest?

Fastest

Slowest

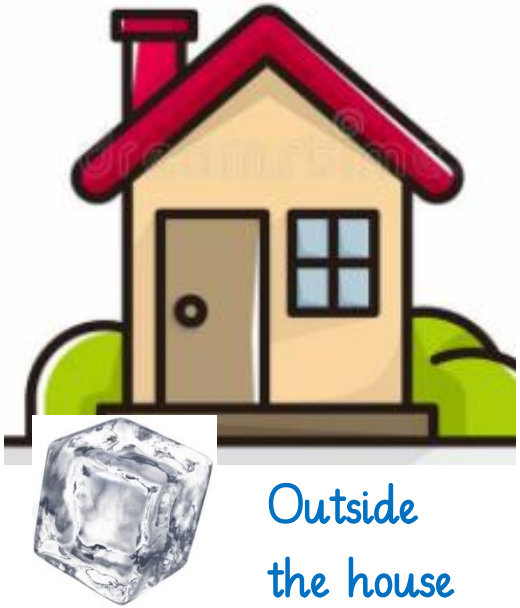

Outside the house

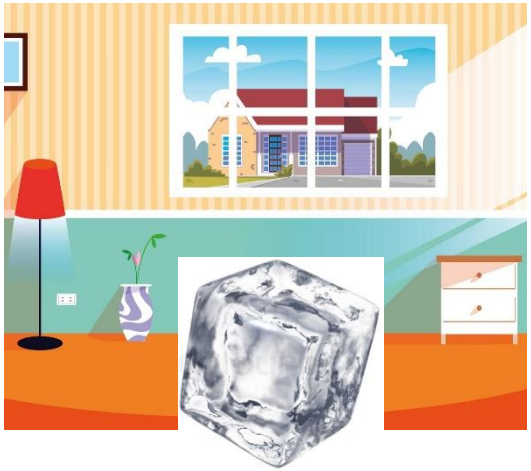

Inside the house

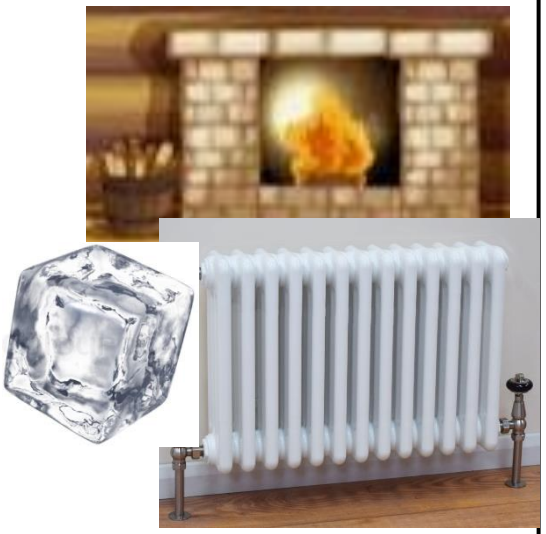

Next to a heat source