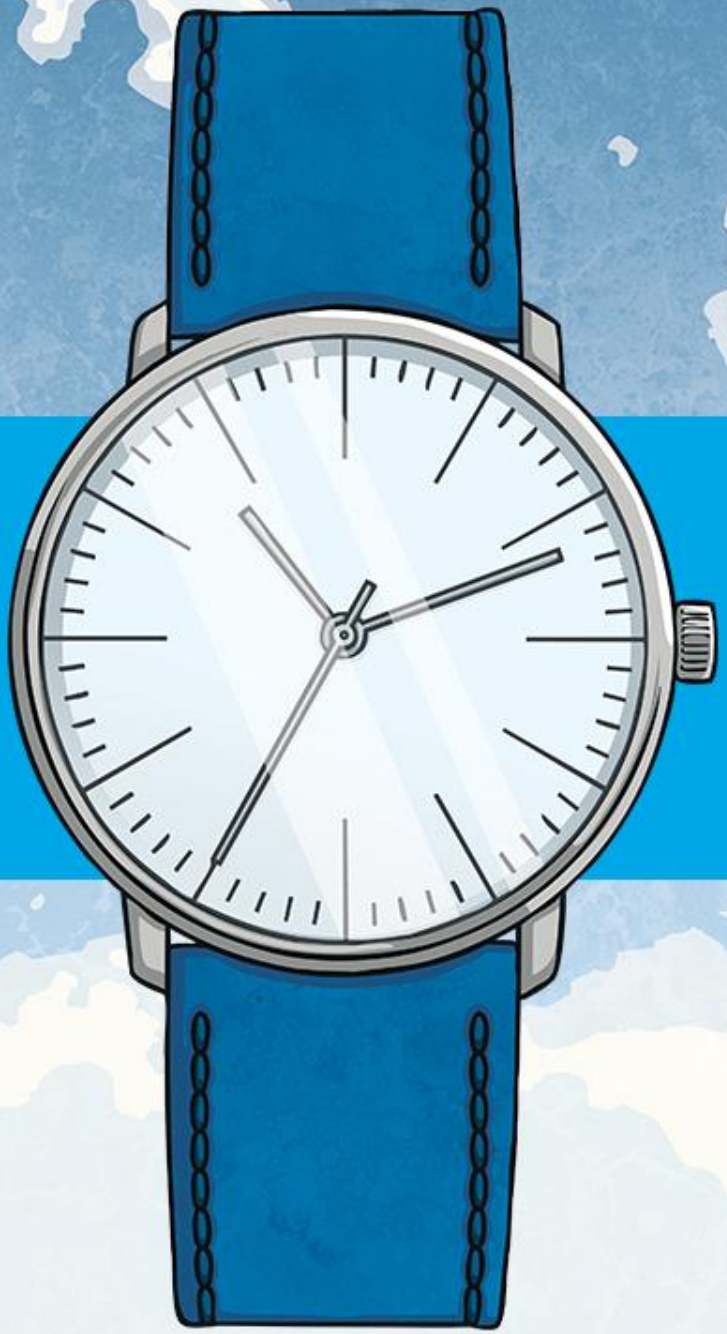

Telling the Time

Five-Minute Intervals

twinkl

twinkl
Quality Standard Approved

At what time do you...

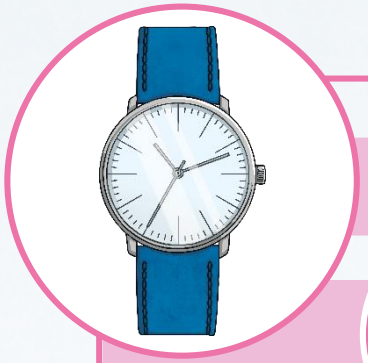

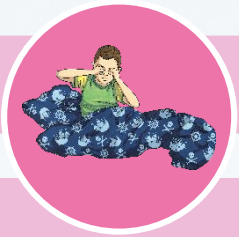

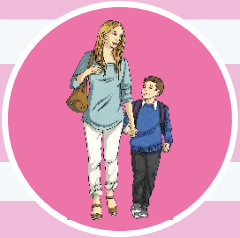

wake up?

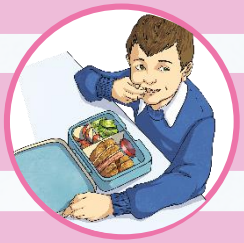

go to school?

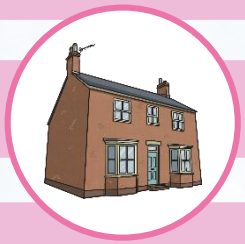

have your lunch?

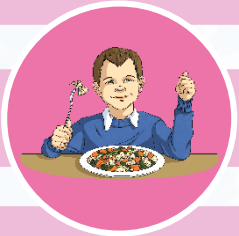

go home?

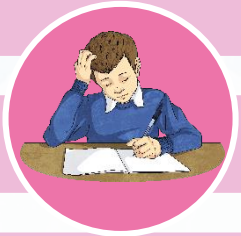

eat dinner?

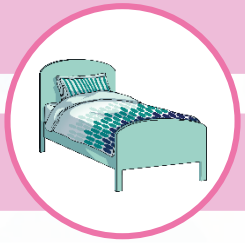

do your homework?

go to bed?

twinkl.com

Telling the Time

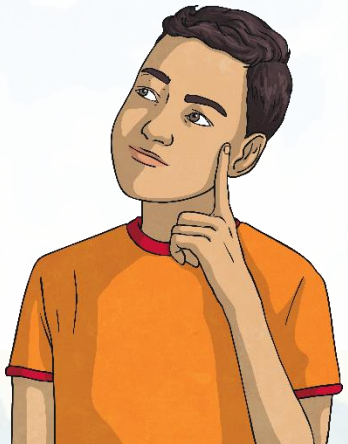

When we are telling the time, it is really important to be able to count in 5s.

Can you count in 5s from 0 to 60?

0 — 5 — 10 — 15 — 20 — 25 — 30

35 — 40 — 45 — 50 — 55 — 60

twinkl.com

Telling the Time

The big hand on the clock counts the minutes and is called **the minute hand.**

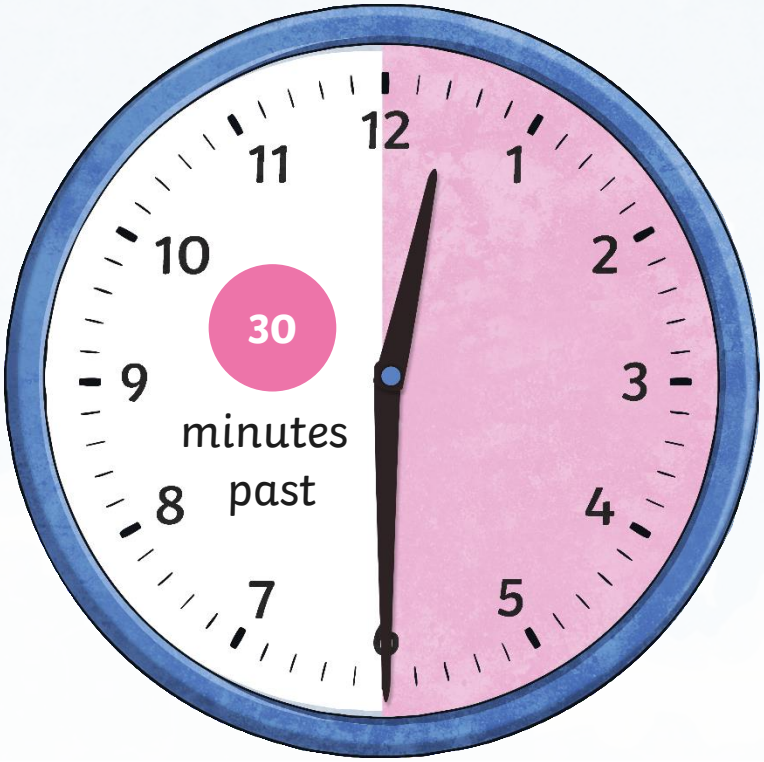

We are going to look now at the minutes **past** the hour.

twinkl.com

When the big hand points to 1, it means...

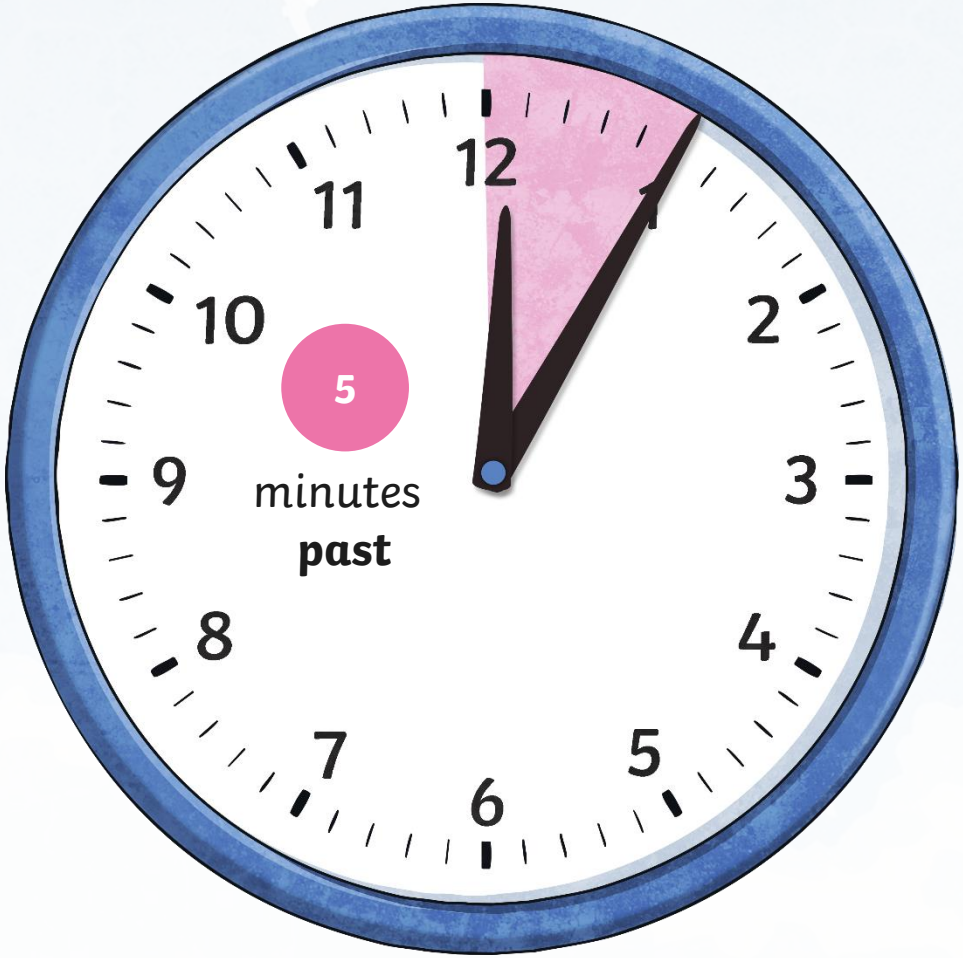

twinkl.com

When the big hand points to 2, it means...

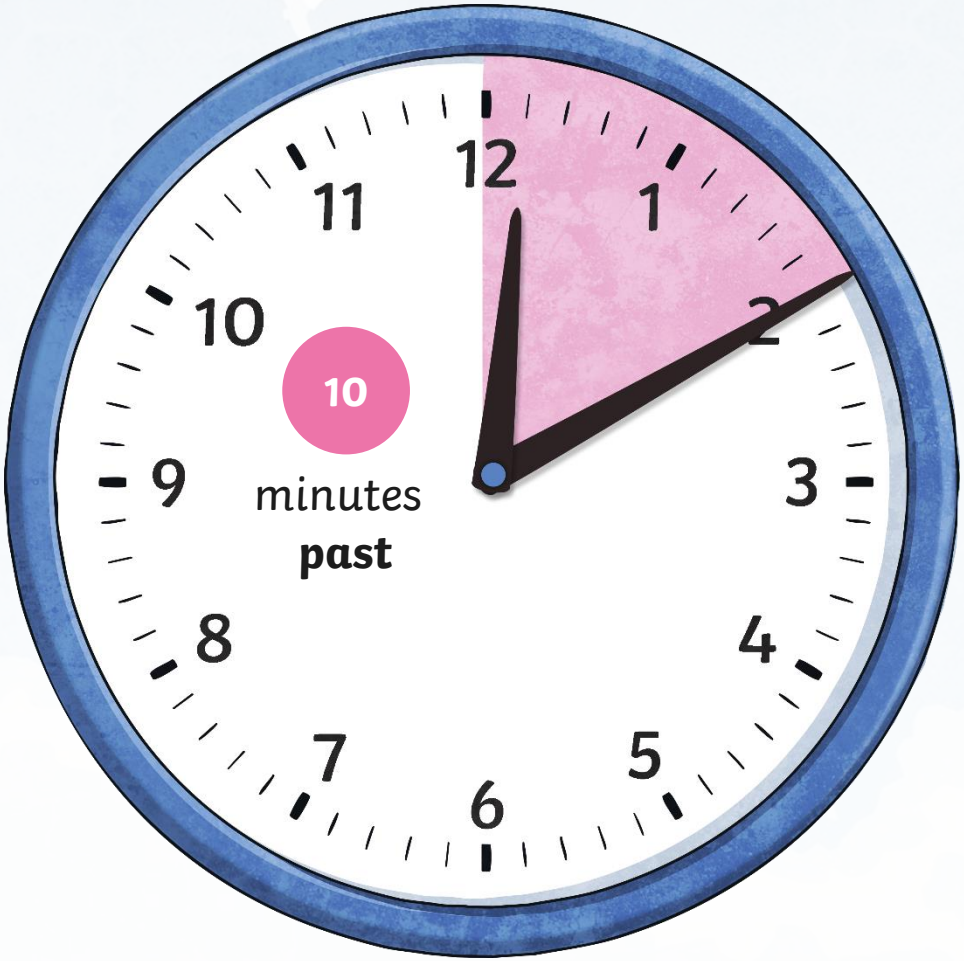

twinkl.com

When the big hand points to 3, it means...

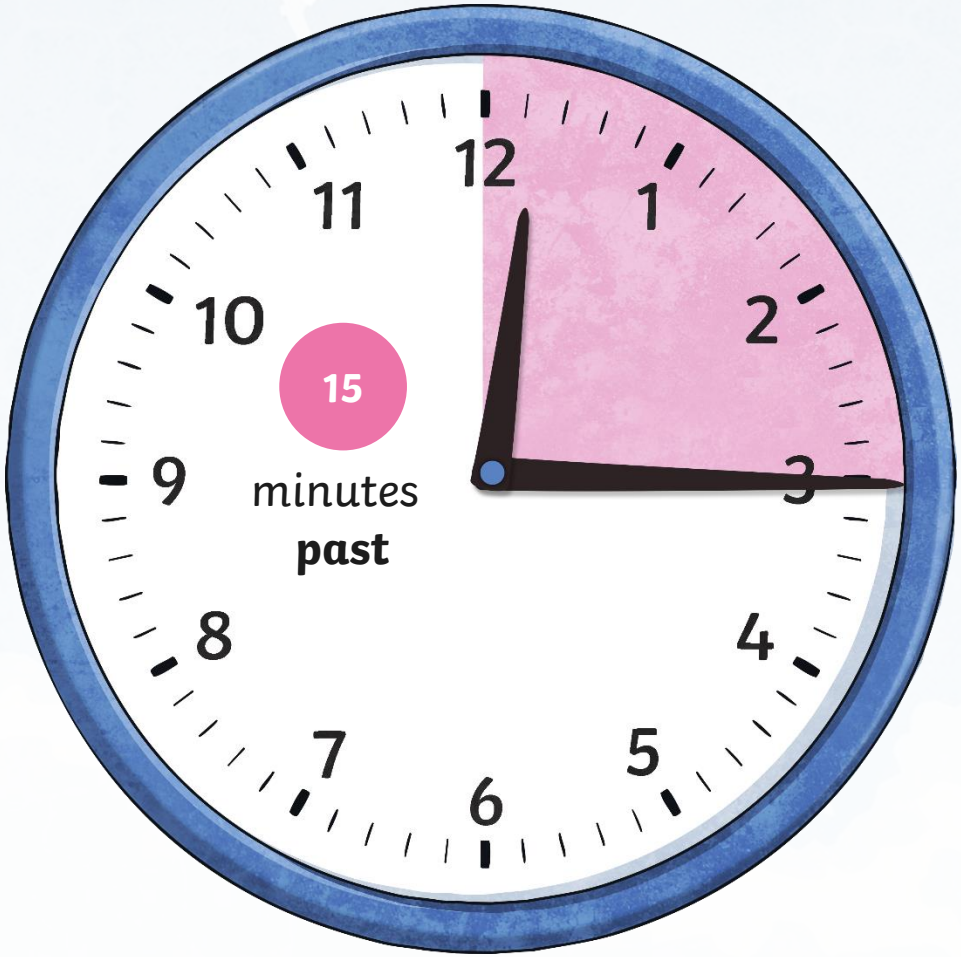

twinkl.com

When the big hand points to 4, it means...

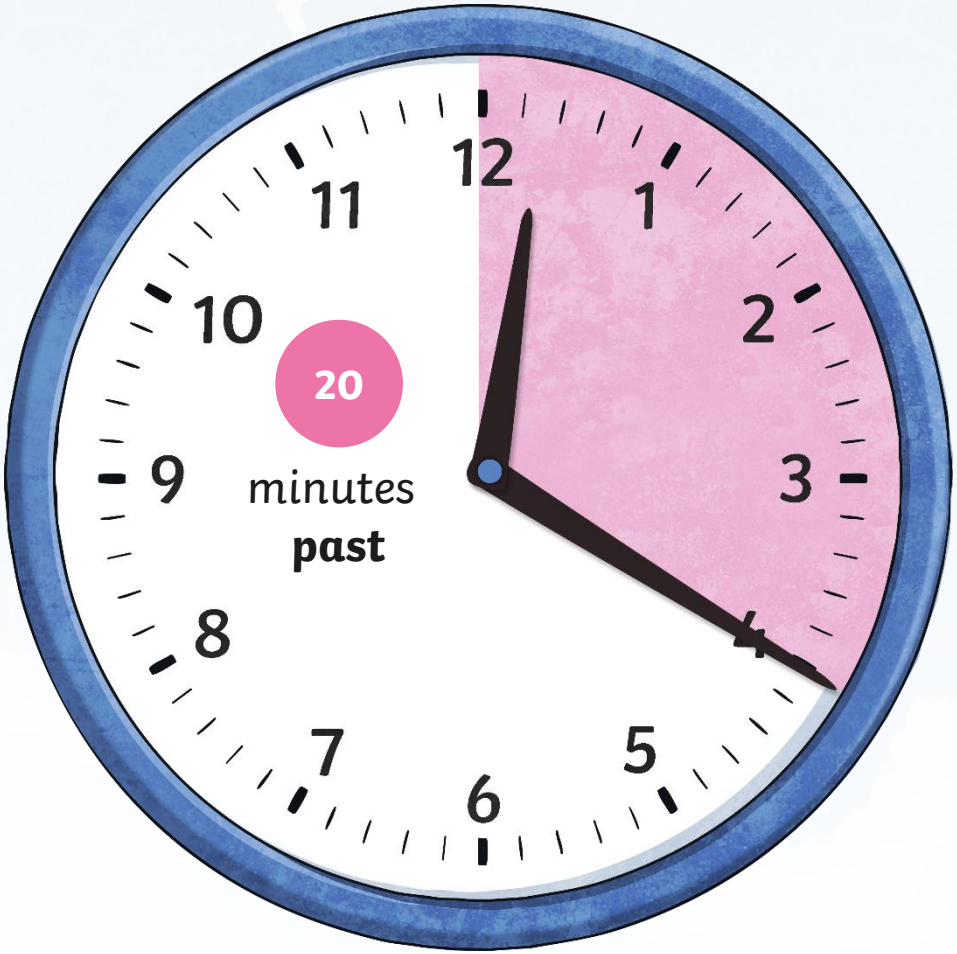

twinkl.com

When the big hand points to 5, it means...

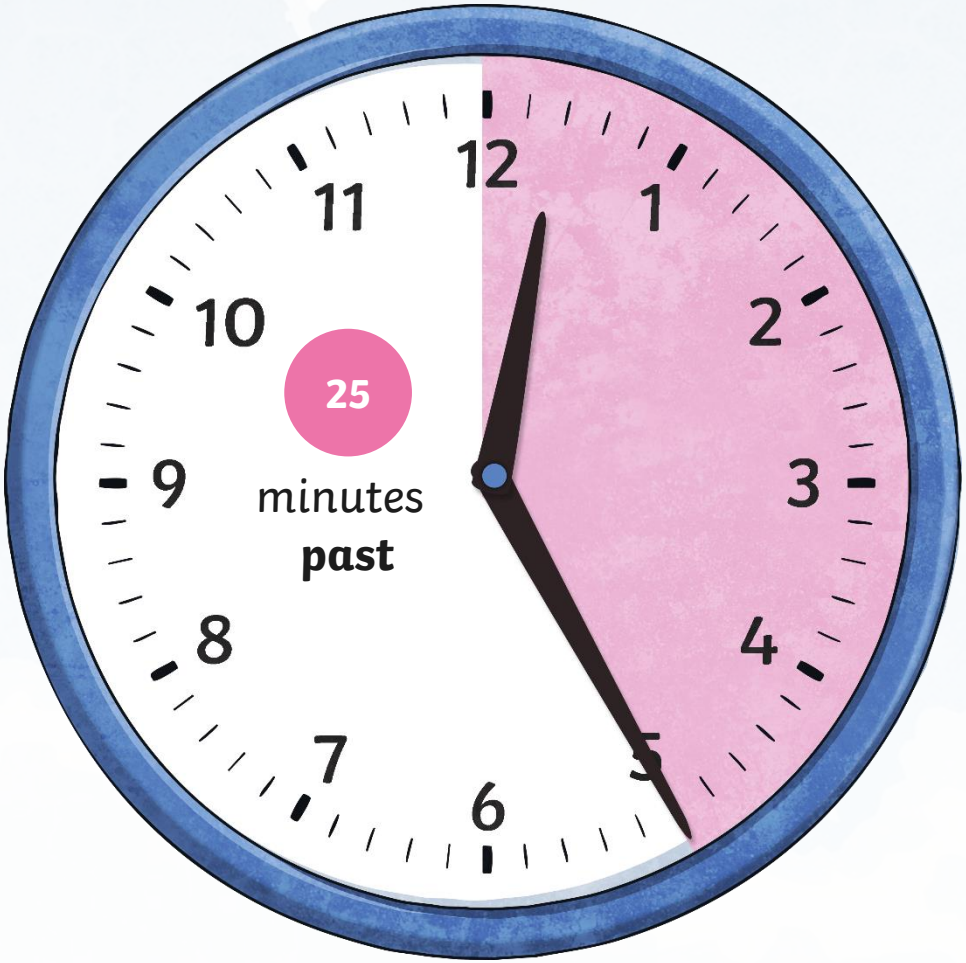

twinkl.com

When the big hand points to 6, it means...

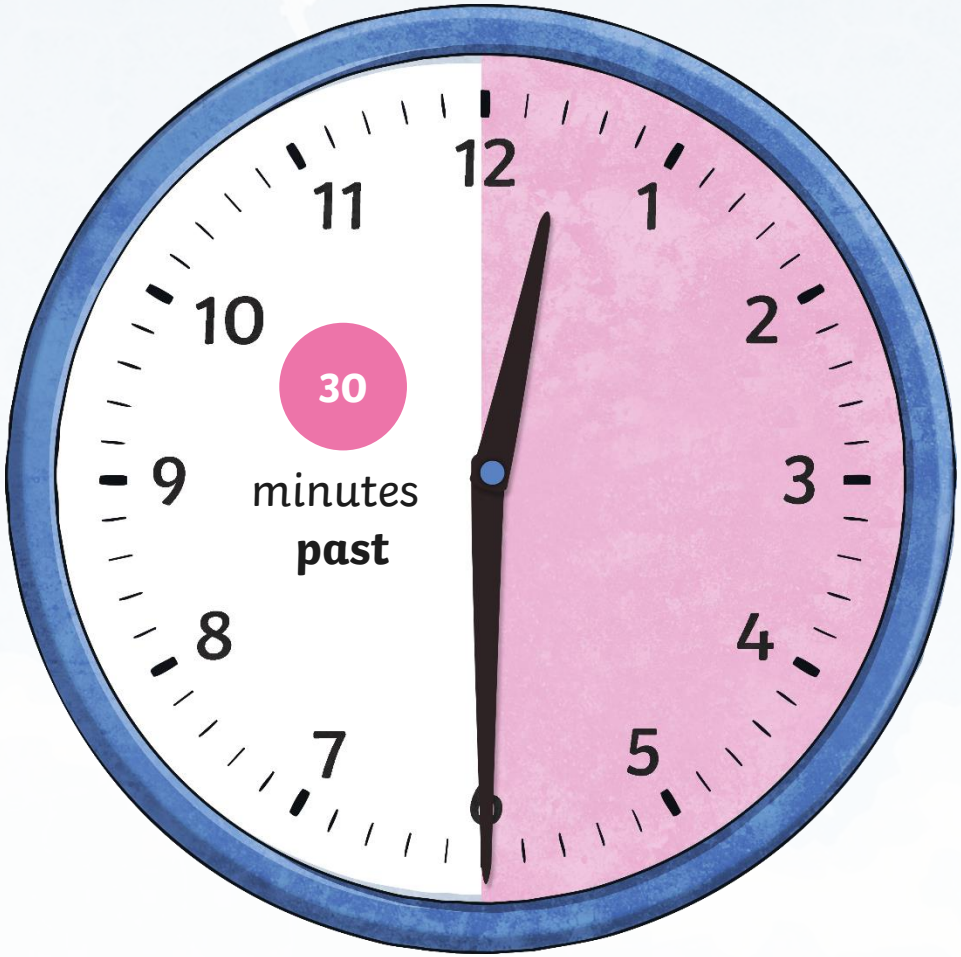

twinkl.com

Telling the Time

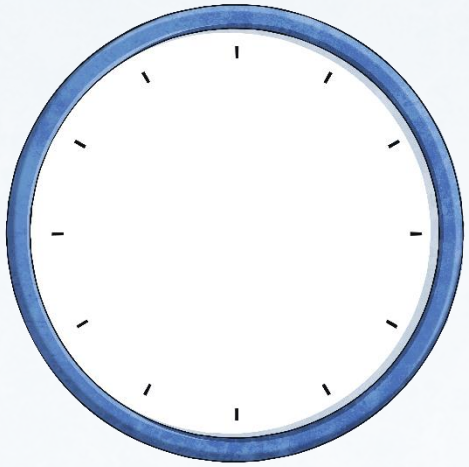

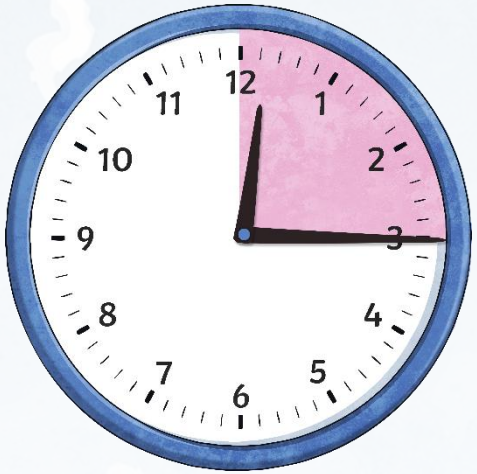

How many minutes are in an hour?

60 minutes

= an hour

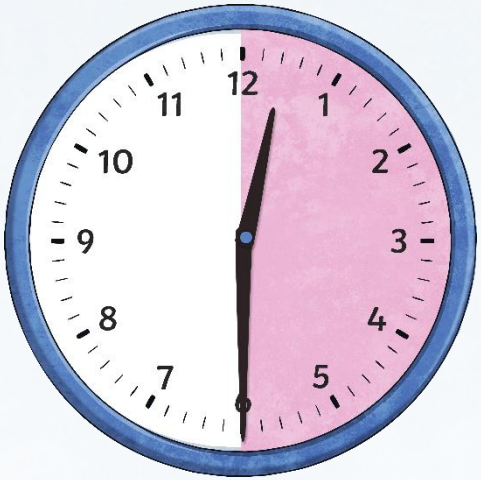

Why is 15 minutes called 'quarter past'?

15 minutes

= a quarter of an hour

Why is 30 minutes called 'half past'?

30 minutes

= half an hour

twinkl.com

What Time Does it Say on the Clock?

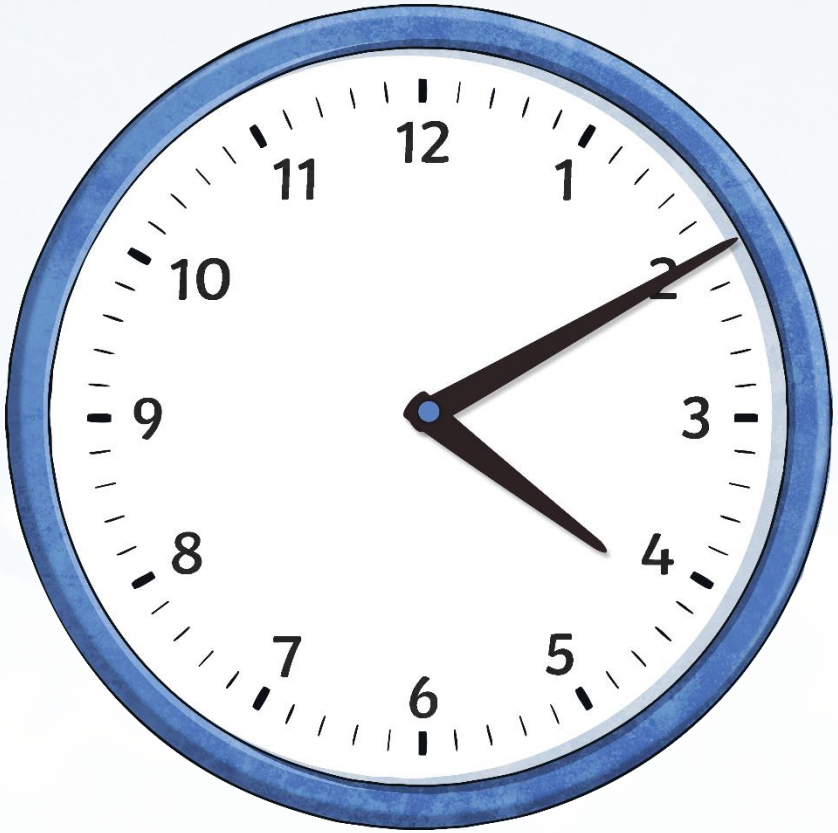

ten past four

or

04:10

twinkl.com

What Time Does it Say on the Clock?

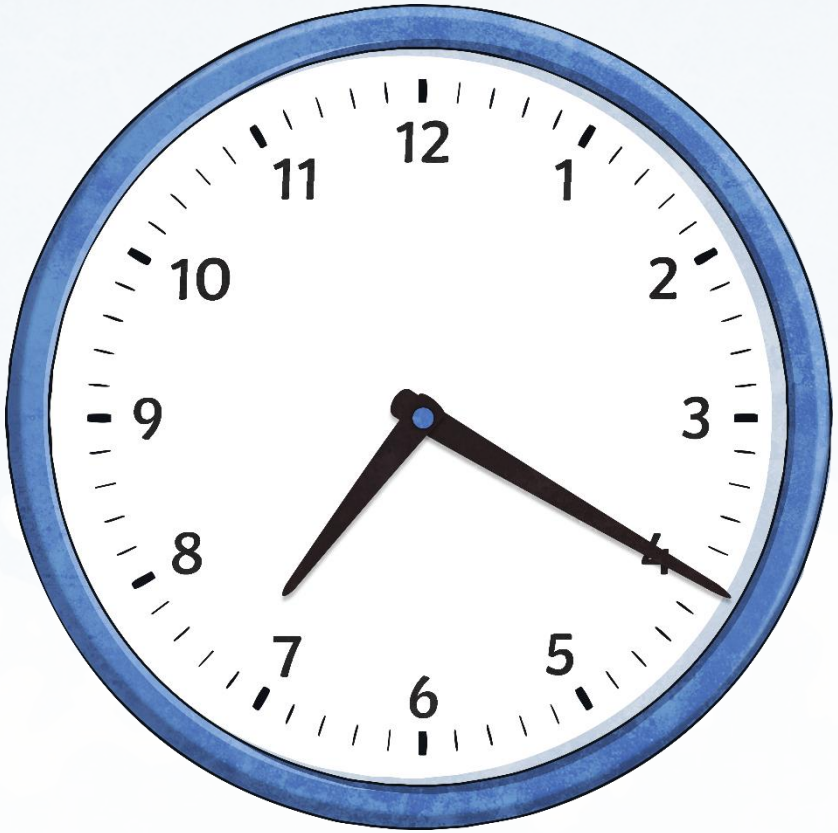

twenty past seven

or

07:20

twinkl.com

What Time Does it Say on the Clock?

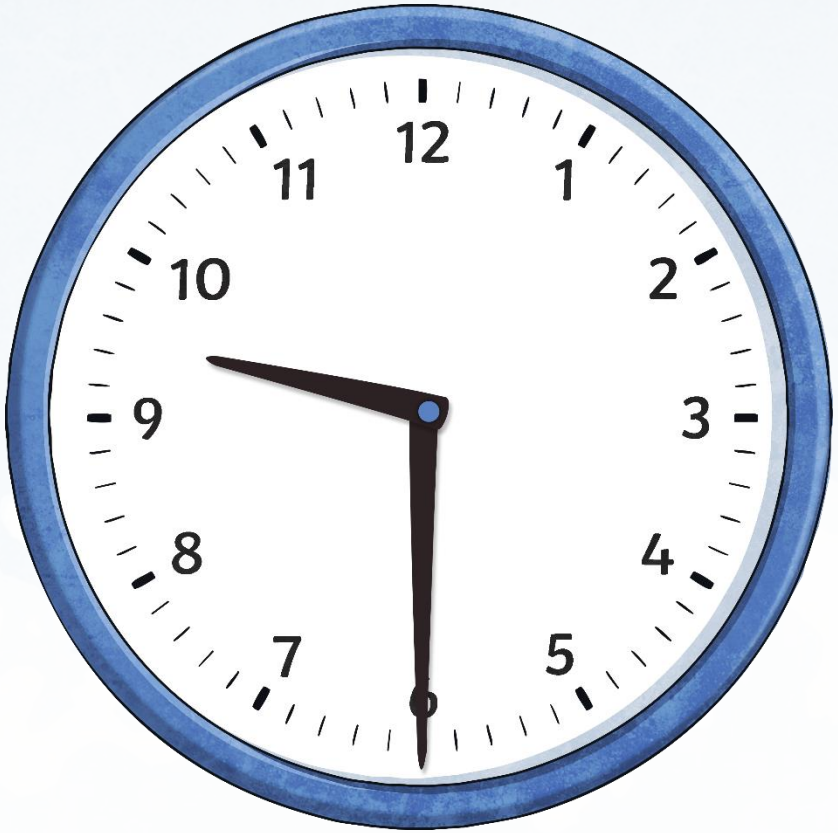

half past nine

or

09:30

twinkl.com

What Time Does it Say on the Clock?

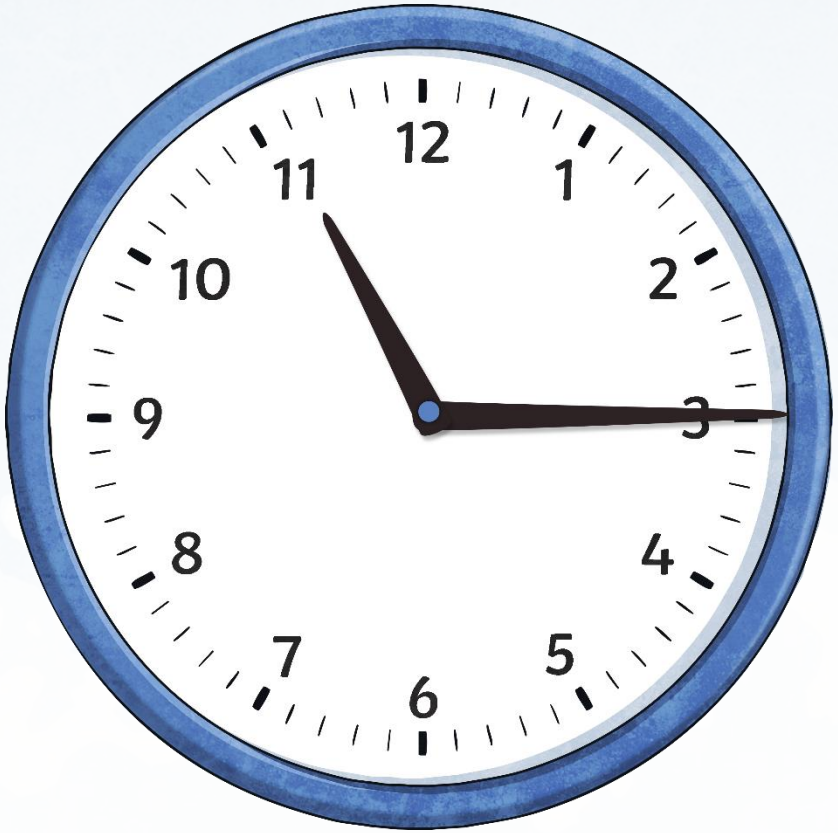

15 minutes past eleven

or

quarter past eleven

or

11:15

twinkl.com

Telling the Time

Now let's look at the other half of the clock.

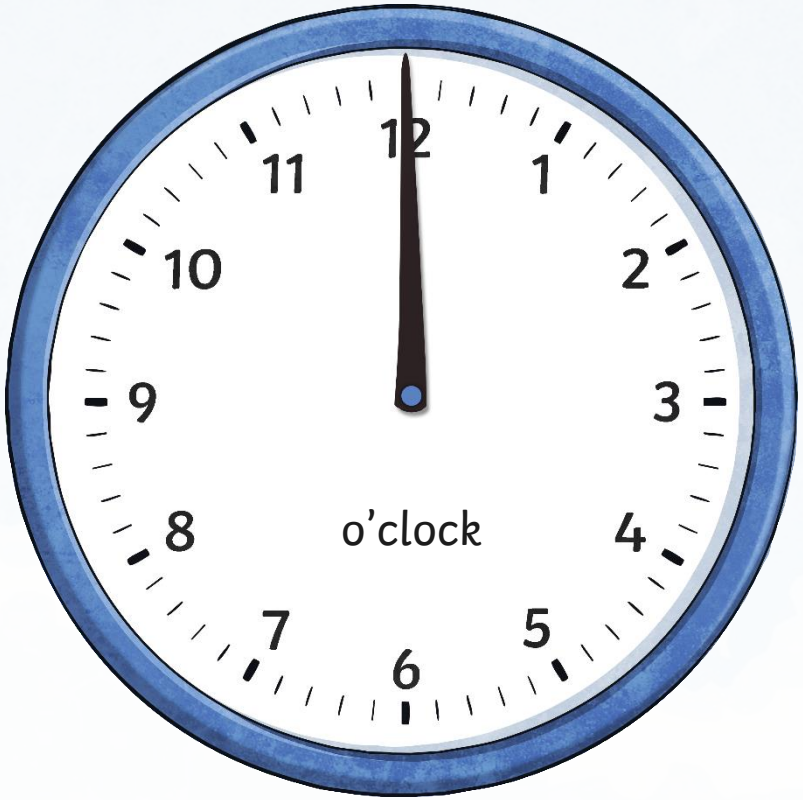

We are going to look at the minutes **to** the next hour.

twinkl.com

When the big hand points to 7, it means...

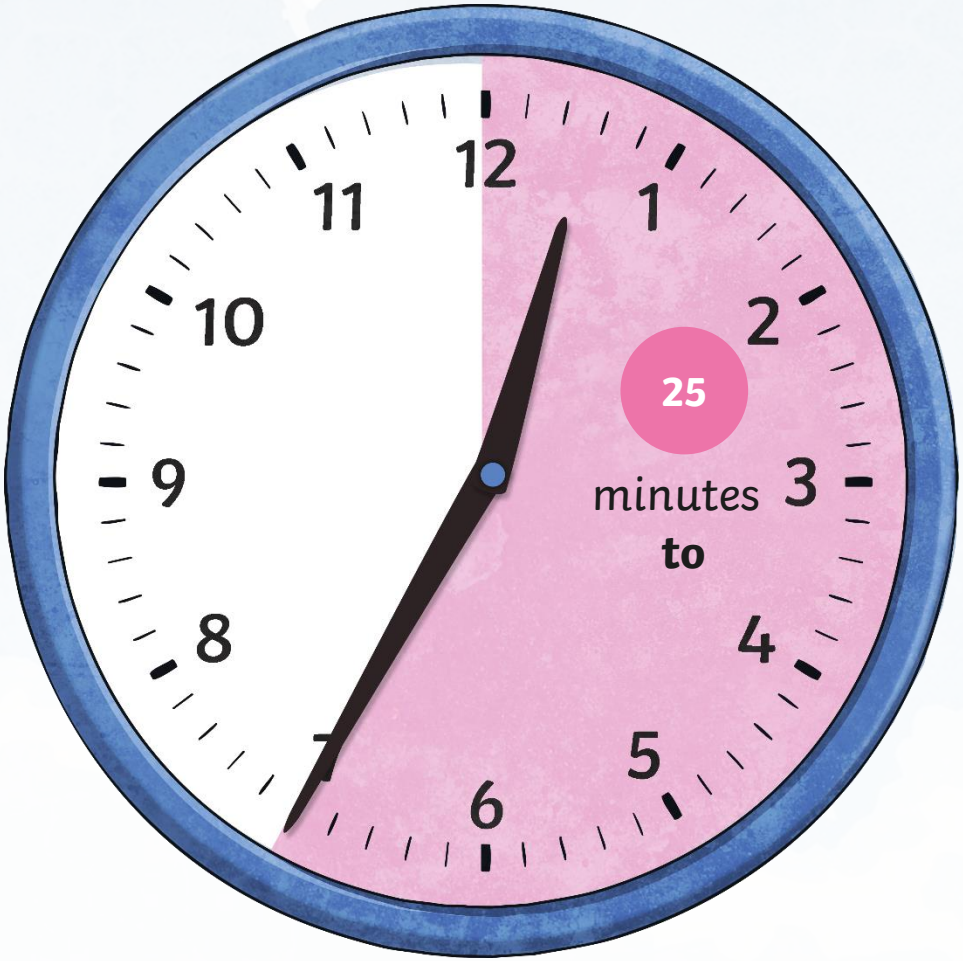

twinkl.com

When the big hand points to 8, it means...

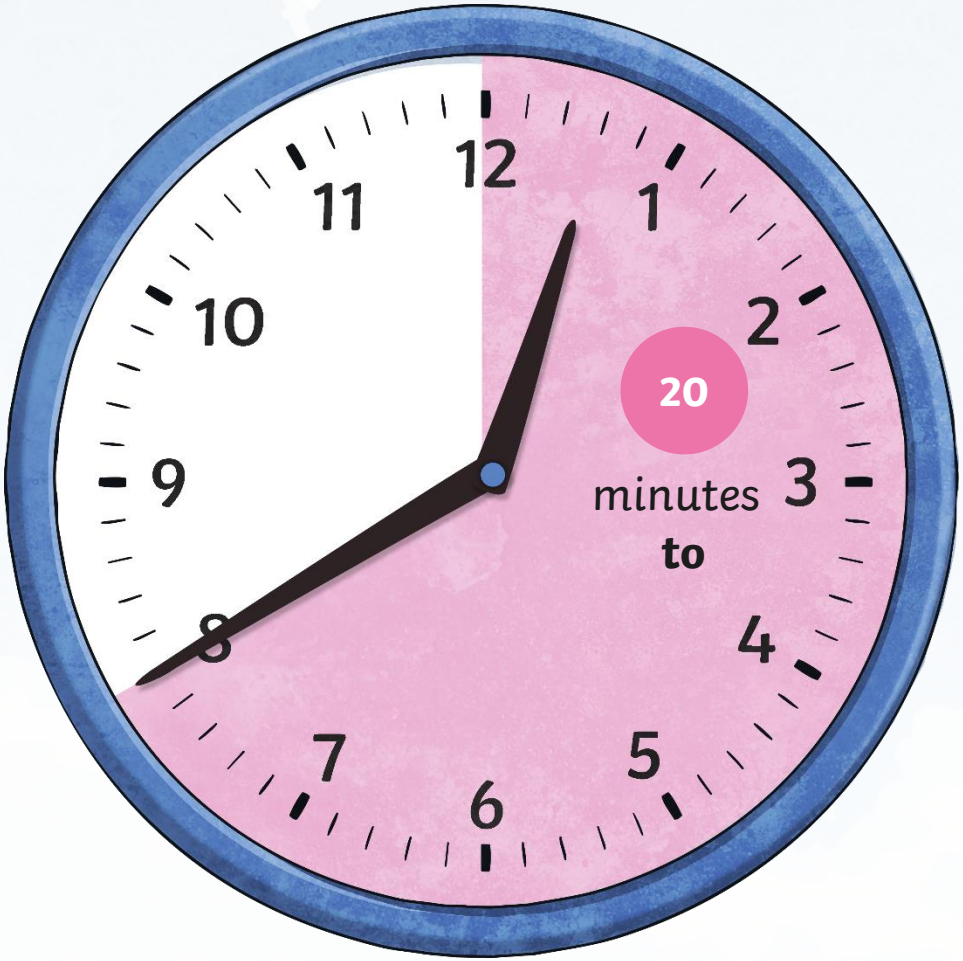

twinkl.com

When the big hand points to 9, it means...

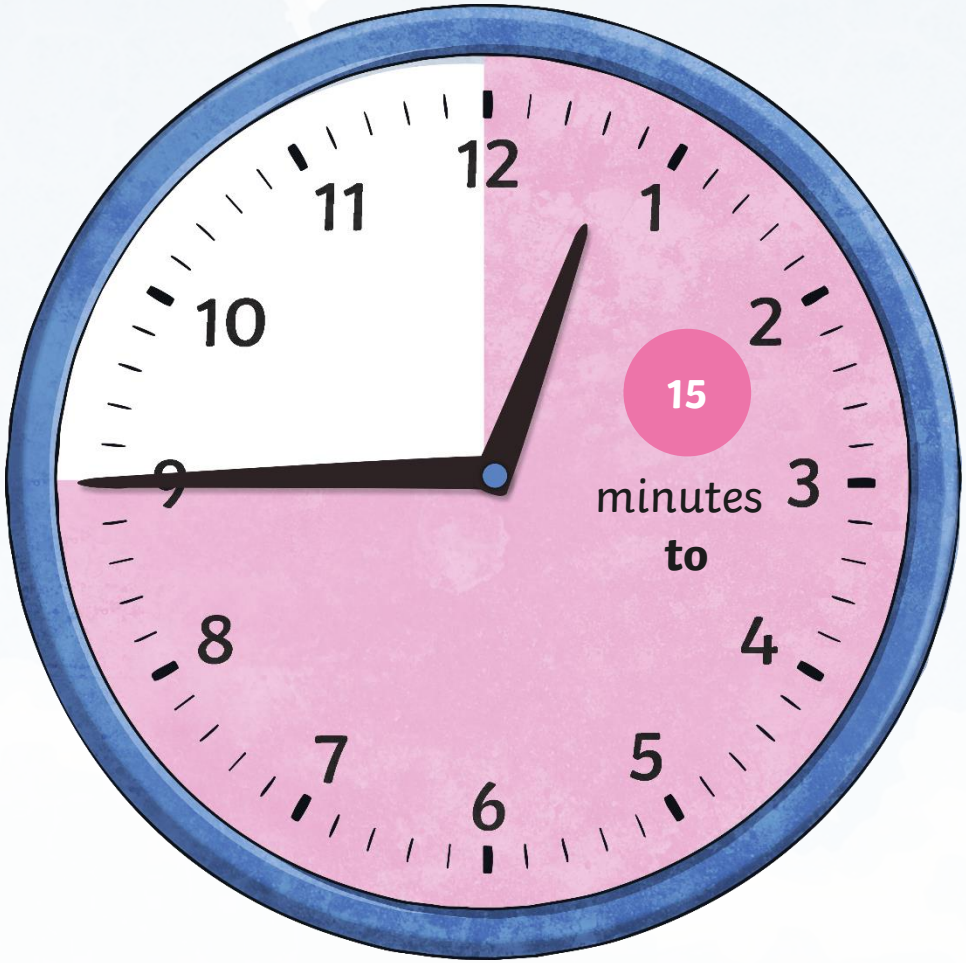

twinkl.com

When the big hand points to 10, it means...

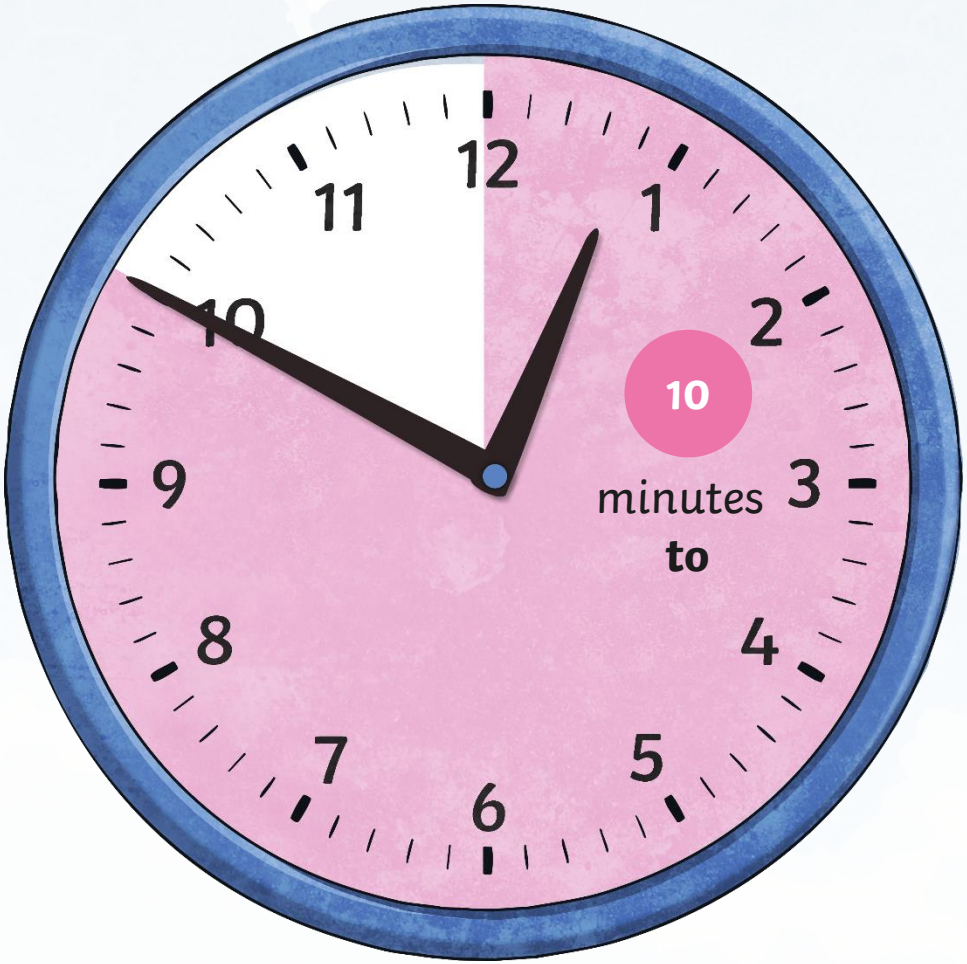

twinkl.com

When the big hand points to 11, it means...

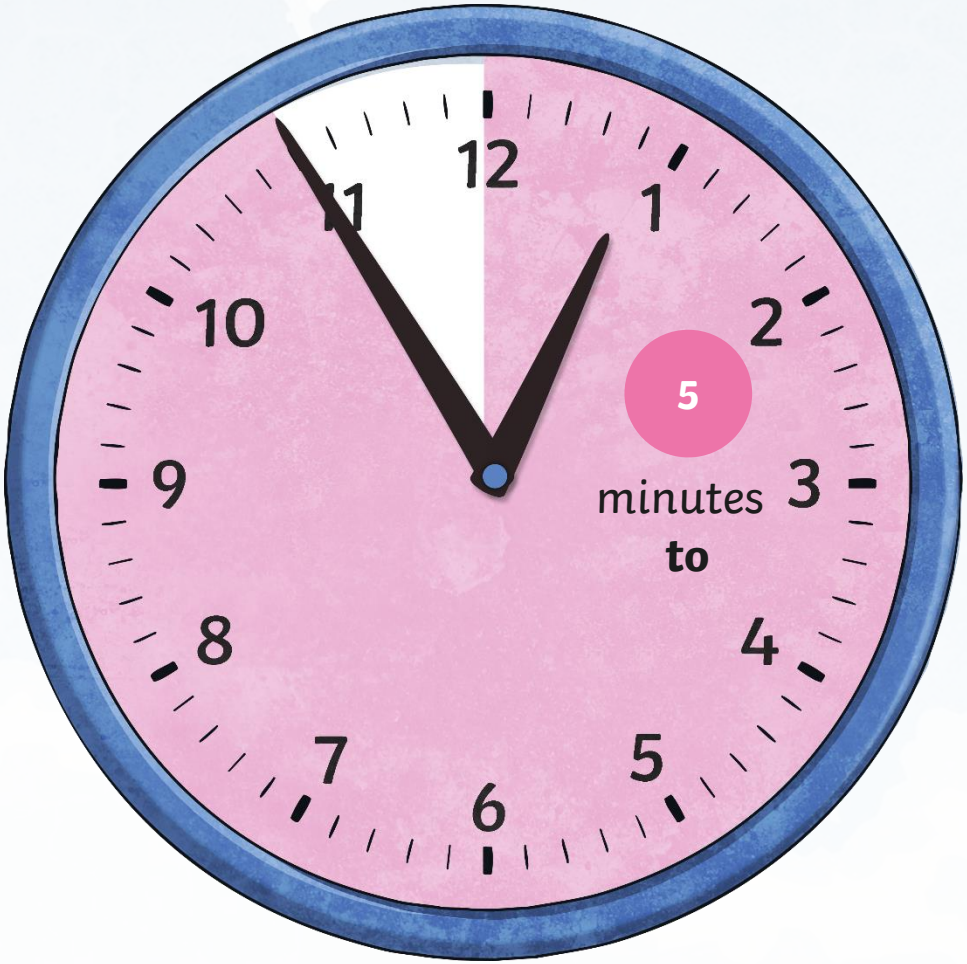

twinkl.com

When the big hand points to 12, it means...

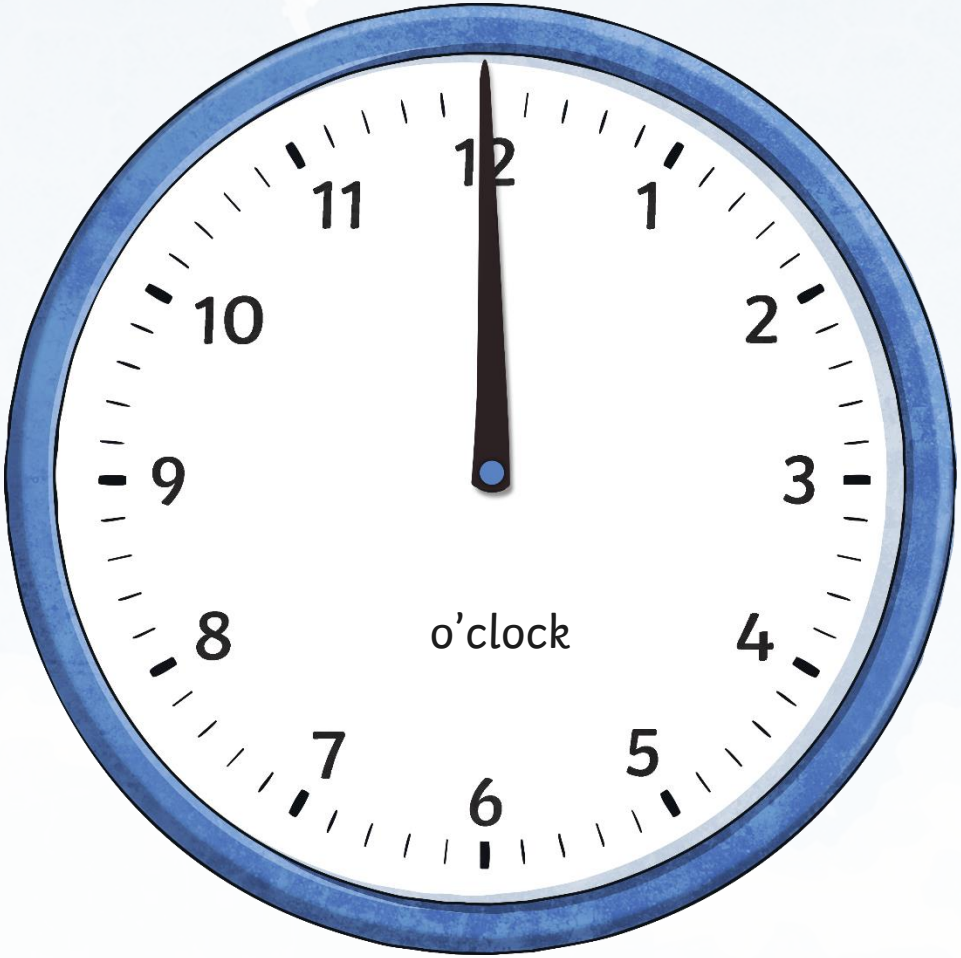

twinkl.com

What Time Does it Say on the Clock?

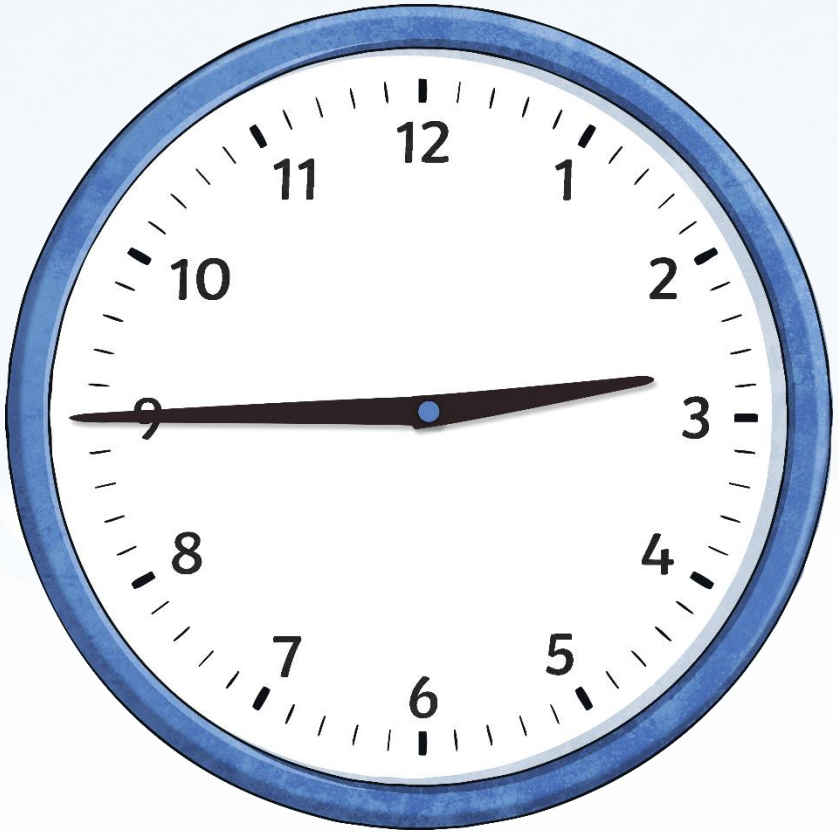

15 minutes to three

or

quarter to three

or

02:45

twinkl.com

What Time Does it Say on the Clock?

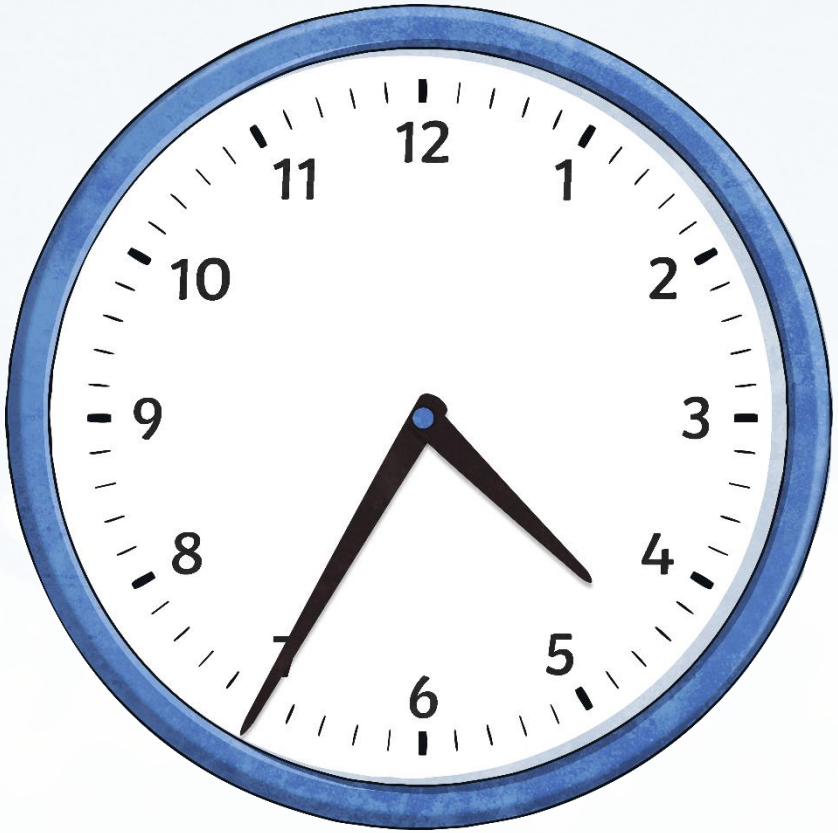

25 minutes to five

or

04:35

twinkl.com

What Time Does it Say on the Clock?

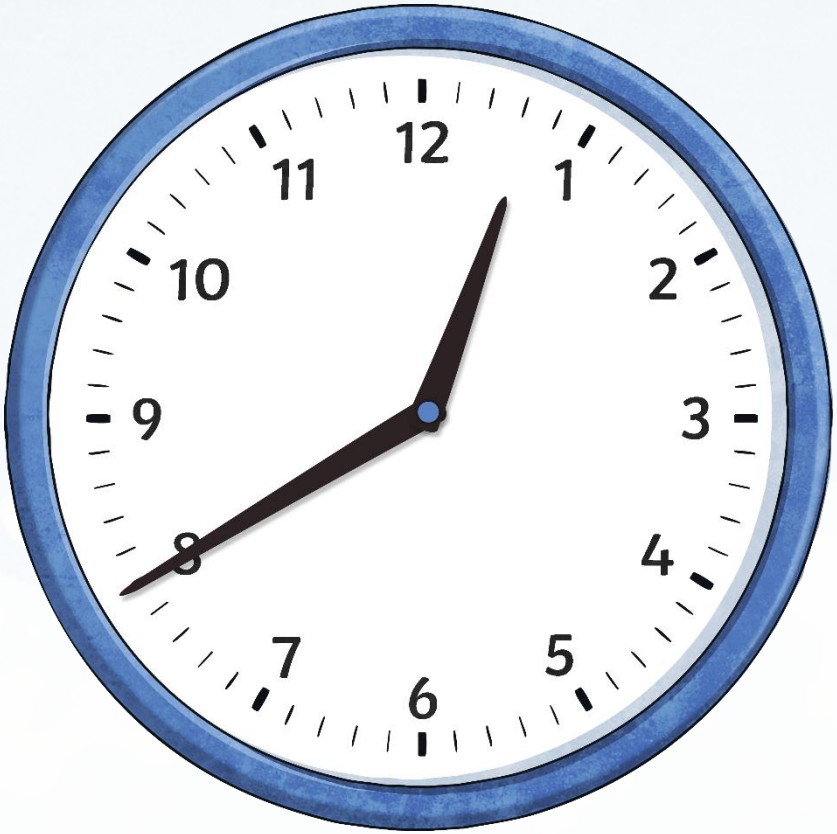

20 minutes to one

or

12:40

twinkl.com

Look at the clock in your room. What time is it now?

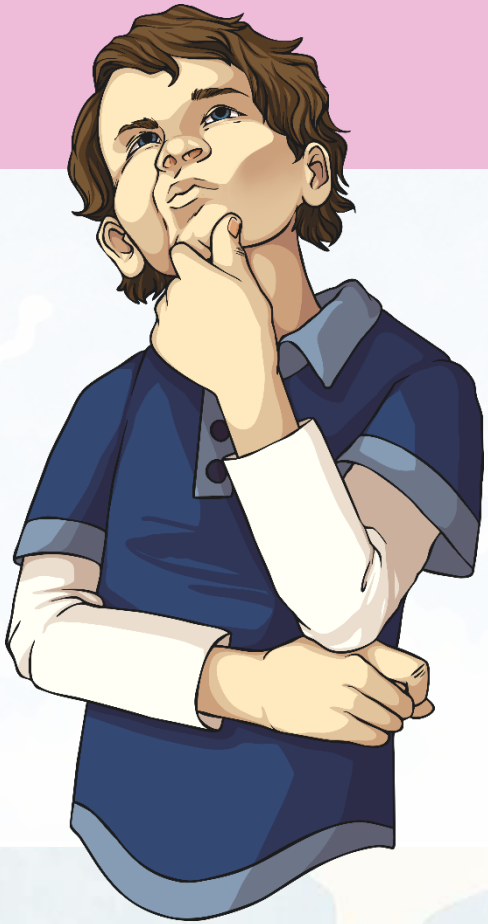

Now complete the time worksheet.

twinkl.com

twinkl

twinkl
Quality Standard
Approved